NOME:_____DATA:___/___/___

1.

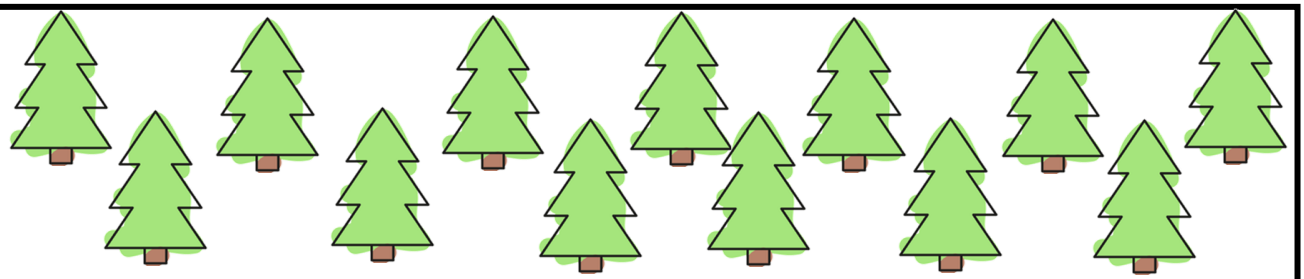

CONTE E CIRCULE AS QUANTIDADES:

11	16	13	4	15	8	7	12	19	20

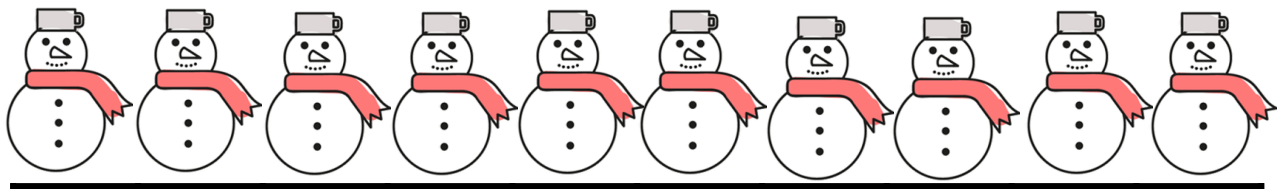

11	14	13	9	15	12	7	17	19	10

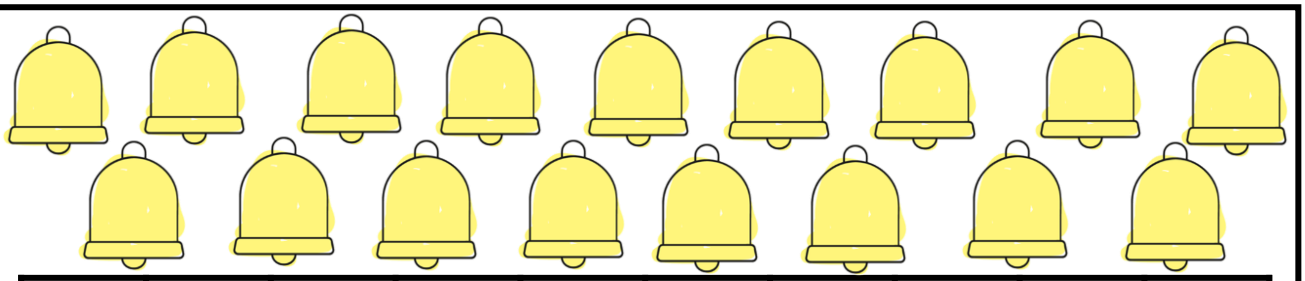

9	8	15	7	20	17	13	19	16	18

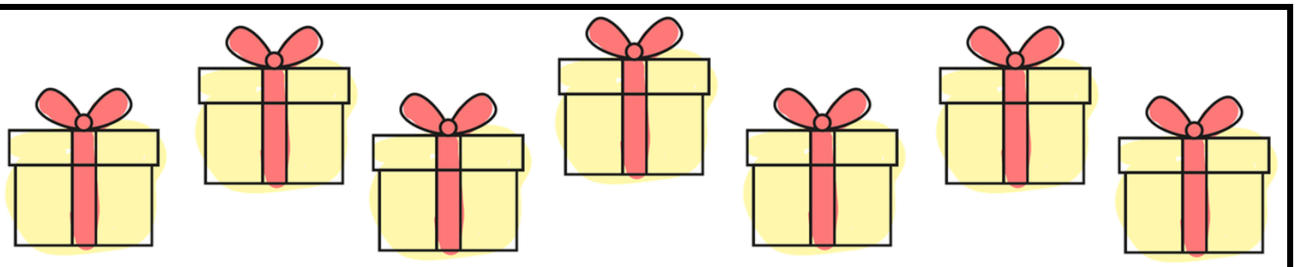

11	16	13	4	15	8	7	12	19	20

NOME:_____DATA:___/___/___

1.VAMOS SOMAR!

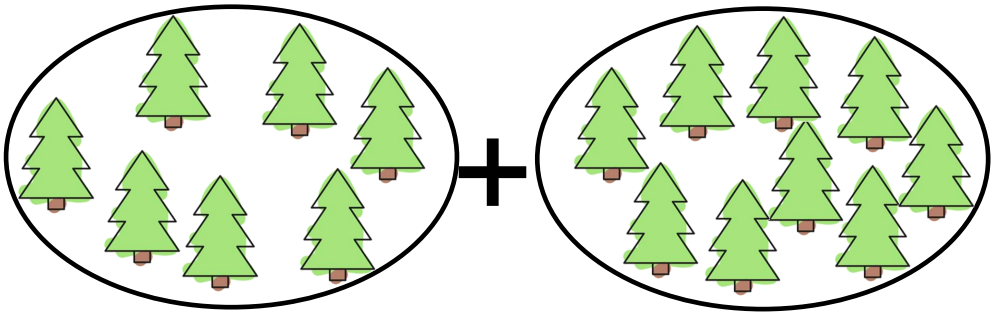

+ = _____

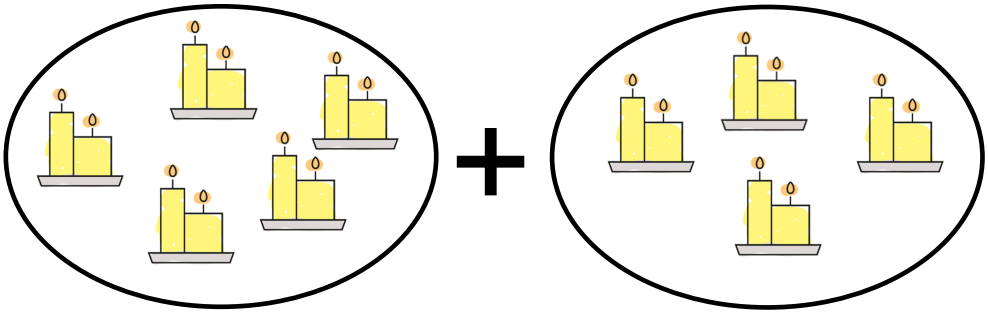

+ = _____

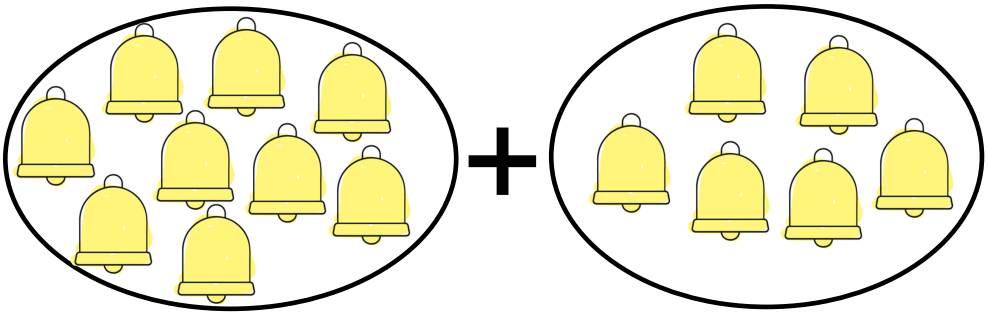

+ = _____

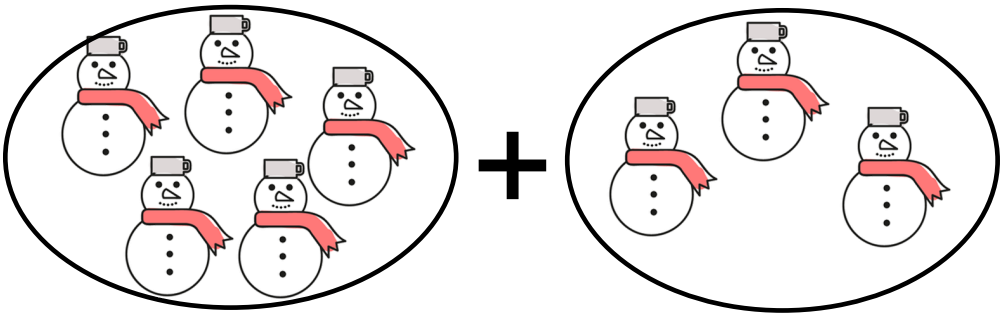

+ = _____

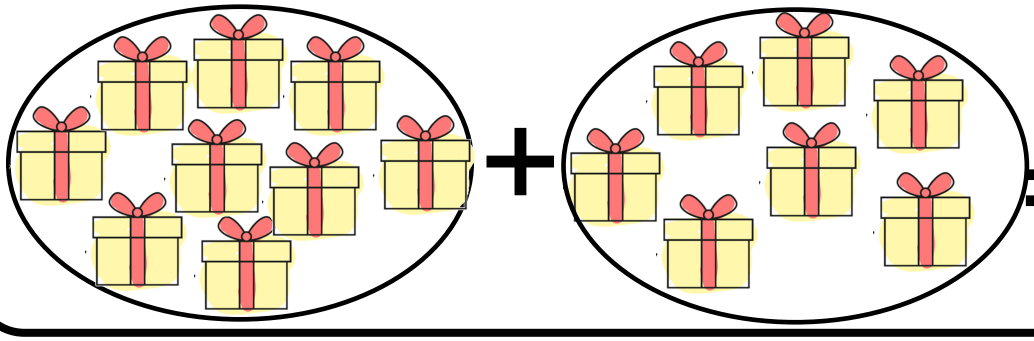

+ = _____

NOME:_____DATA:___/___/___

1.OBSERVE A TABELA.

0	1	2	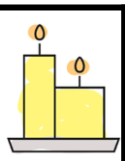	4	5	6	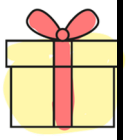	8	9
10	11	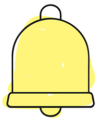	13	14	15	16	17	18	19
20	21	22	23	24	25	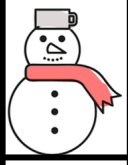	27	28	29
30	31	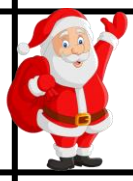	33	34	35	36	37	38	29
40	41	42	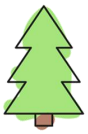	44	45	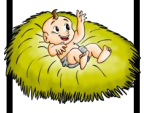	47	48	49

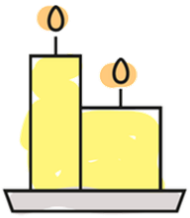

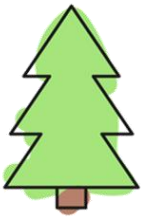

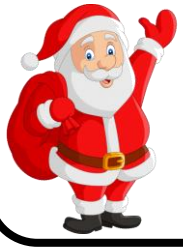

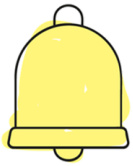

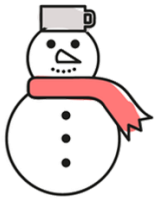

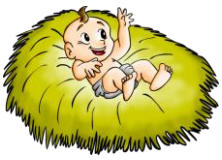

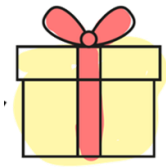

ESCREVA OS NÚMEROS QUE OCUPAM O LUGAR DE CADA FIGURA.